Y5

Name: .....

Homework Sheet 40: Area and Perimeter

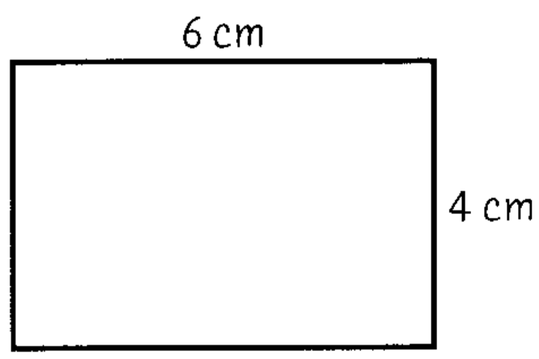

Example

Area = (6×4) cm^2
= 24 cm^2

Perimeter = $2 \times (6 + 4)$ cm
= 2×10 cm
= 20 cm

Measure each shape and complete the boxes.

1

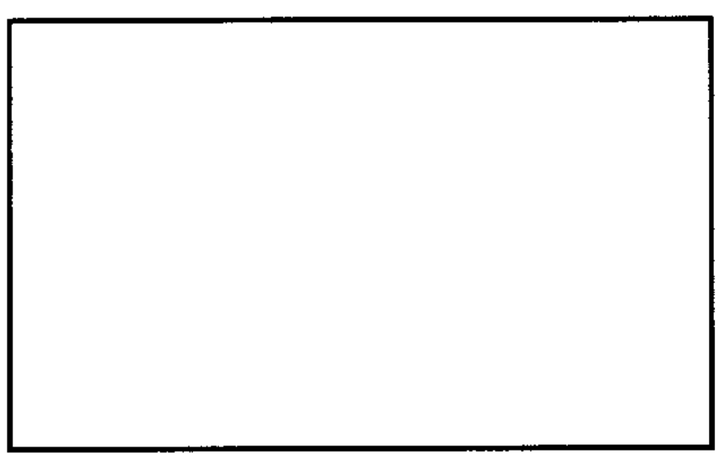

Area = _____ cm^2

Perimeter = _____ cm

2

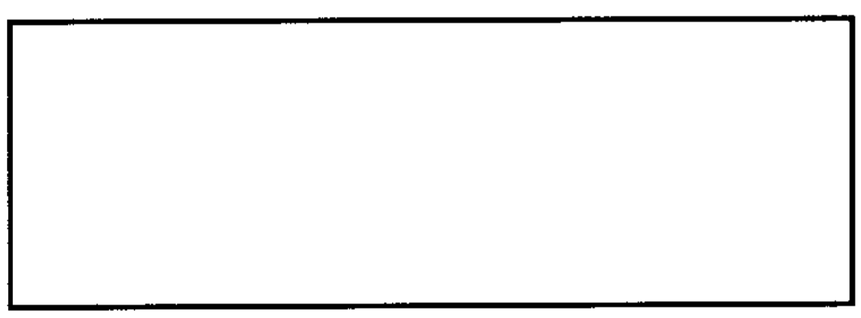

Area = _____ cm^2

Perimeter = _____ cm

3 Complete the table showing the measurements of rectangles.

Length	8 cm	7 cm	9 cm			
Breadth	2 cm			6 cm	4 cm	5 cm
Perimeter			24 cm		28 cm	
Area		35 cm^2		48 cm^2		60 cm^2

4 A square field has an area of 10 000 m^2.
What is its perimeter? _____ m

5 A square garden has a perimeter of 80 metres.
What is its area? _____ m^2