Sheet 48 How much change?

Write the change in the box.

A

4p [1] p

2p [ ] p

7p [ ] p

6p [ ] p

9p [ ] p

8p [ ] p

B

11p [1] p change

15p [ ] p change

13p [ ] p change

10p [ ] p change

11p [ ] p change

17p [ ] p change

C

35p [15] p

18p [ ] p

24p [ ] p

65p [ ] p

29p [ ] p

50p [ ] p

80p [ ] p

75p [ ] p